Welcome to the Y6 SATS Parents Workshop

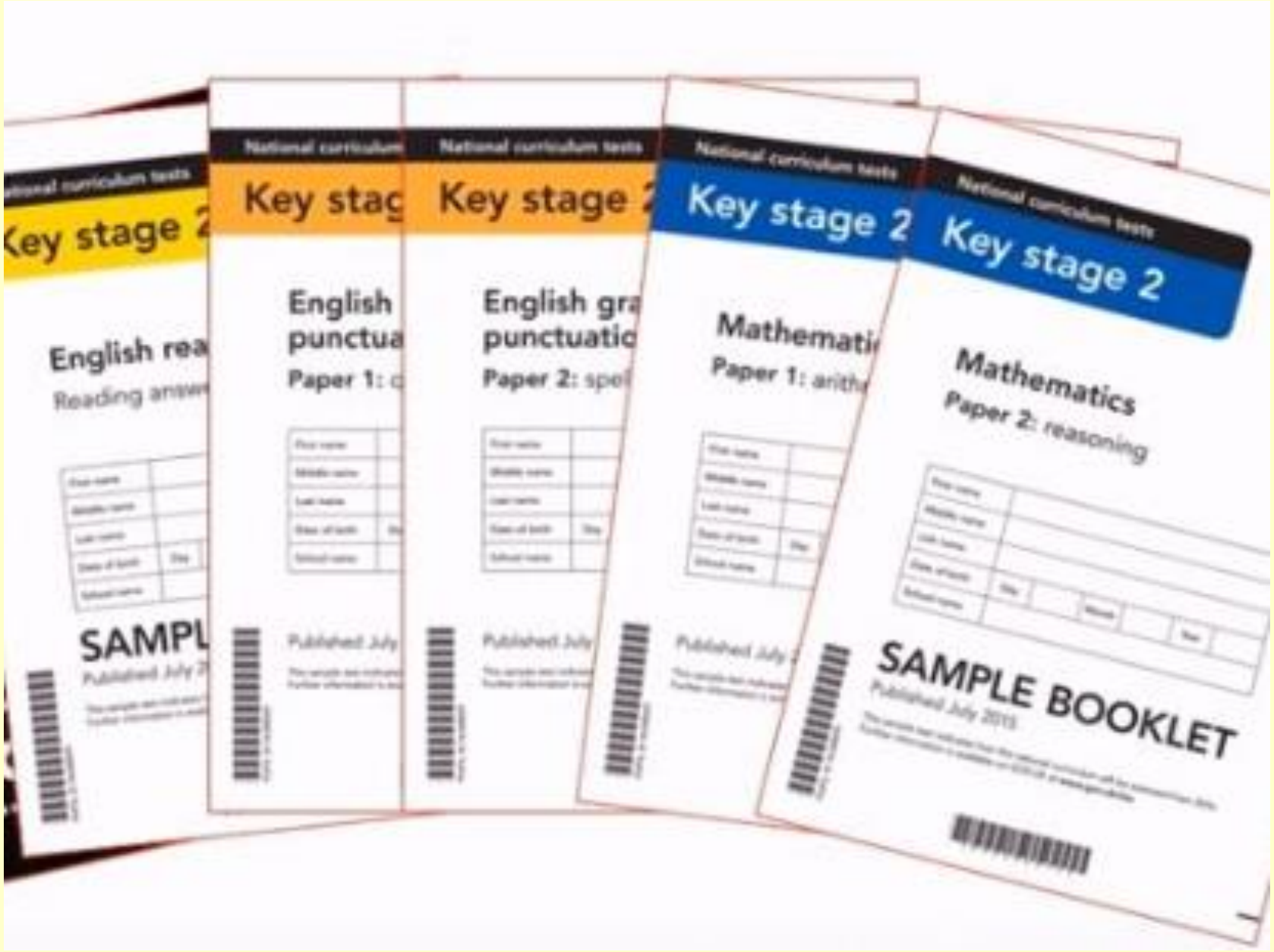

What are SATS?

What are SATS?

- End of Key Stage Assessments

  (Standard Attainment Tests)
- When?

  end of KS1 (Year 2) * *discontinued from this year*

  end of KS2 (Year 6)

  end of KS3 (Year 9)

SATS Week

- Middle of May (w/b Monday 13th May)
- Try to keep things as normal as possible!
- Before each session – snack and squash!
- Please pack an extra snack
- Use Fox Class and the Hall - all things off walls
- Mrs Wilson & Mrs Watkins
- All children have the same tests
- Governors – as observers

SATS Week

Date	Activity
Monday 13 May 2024	English grammar, punctuation and spelling papers 1 and 2
Tuesday 14 May 2024	English reading
Wednesday 15 May 2024	Mathematics papers 1 and 2
Thursday 16 May 2024	Mathematics paper 3

Grammar, Punctuation & Spelling (GPS)

- 45 minutes (Paper 1)
- GPS questions - 50 marks from Paper 1
- Spelling – 20 marks from Paper 2
- Expected (2023) – 36 marks
- Higher Scaled Score (2023) – 55 marks

Tick **one** box in each row to show whether the sentence is a **question**, a **statement** or a **command**.

Sentence	Question	Statement	Command
In autumn, many trees lose their leaves			
Look at the trees carefully			
Scientists are studying how trees can live for thousands of years			
How can you tell a tree's age			

Insert a pair of **brackets** in the correct place in the sentence below.

The highest mountain in Great Britain is Ben Nevis 1,344 metres in Scotland.

Circle the two words that are **antonyms** in the sentence below.

What looked like a worthless collection of rusty metal turned out to include ancient coins and valuable jewellery.

Which sentence uses **capital letters** correctly?

Tick **one**.

We are going to see a Play by Shakespeare. ☐

There is a new Doctor at the local Hospital. ☐

There is a Class Visit to the museum next week. ☐

He is trying to swim the English Channel. ☐

Reading

- 60 minutes
- 3 different texts
- 50 marks
- Some questions are multiple choice; others require short answers and some require an extended response or explanation.
- Expected (2023) –24 marks
- Higher Scaled Score (2023) – 38 marks

17 Look at the section headed: ***What's so different about the bumblebee?***

The text refers to the bumblebees' *cousins*.

Who are their *cousins*?

_____

39 What impressions do you get of the relationship between Piper and Micah?

Give **two** impressions, supporting your answer with evidence from the text.

1. _____

_____

_____

2. _____

_____

_____

3 marks

Mathematics

- three tests: Paper 1, Paper 2 and Paper 3.

- Paper 1 is for arithmetic, lasting for 30 minutes, covering calculation methods for all operations, including use of fractions, percentages and decimals.
- Papers 2 and 3 cover problem solving and reasoning, each lasting for 40 minutes.

- Expected (2023) – 56 marks
- Higher Scaled Score (2013) – 94 marks

14 $25.34 \times 10 =$

1 mark

15 $60 \div (30 - 24) =$

1 mark

17 These two shapes have the **same** perimeter.

regular hexagon

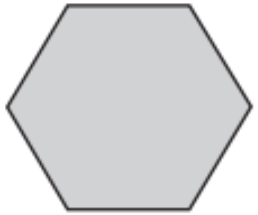

square

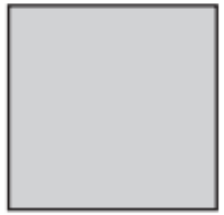

Not actual size

The length of each side of the **hexagon** is **8** centimetres.

Calculate the **area** of the **square**.

Show your method

cm^2

2 marks

18 Circle the **prime** number.

95 89 87

Explain how you know the other numbers are **not** prime.

Writing

- Teacher Assessment – Mrs Wilson’s judgement
- End of June
- Working Towards / Expected / Greater Depth

Access Arrangements

- Reader
- Scribe
- Transcribe
- Extra time (needs to be applied for)

Results

School gets results early/mid July

Results in with annual report

What to do at home ….

- Reading
  - read a range – books, Newsround
  - play scanning/ skimming for information game
- GPS
  - word class game

letter	common noun	adjective	verb	adverb

  - BBC Bitesize games
- Maths
  - Times Table Rock Stars
  - Times tables!
  - BBC Bitesize games

Any questions?

Feel free to stay or go!